3D Object Properties

Cut out the names of the shapes and match them to the correct shape.

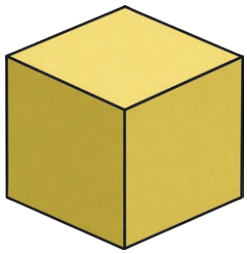	Sphere
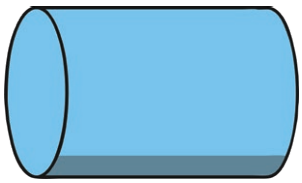	Rectangular Prism
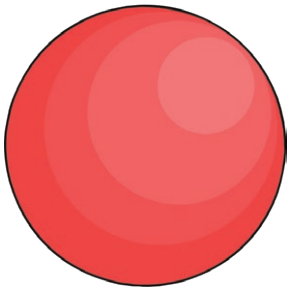	Cube
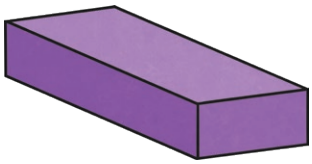	Cone
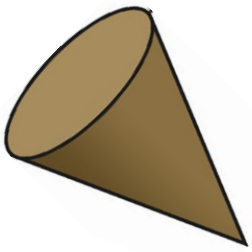	Cylinder

3D Object Properties

Cut out the names of the shapes and match them to the correct shape.

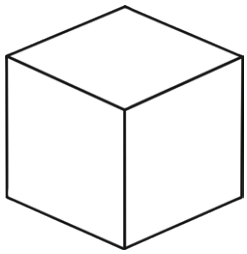	**Sphere**
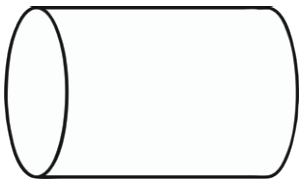	**Rectangular Prism**
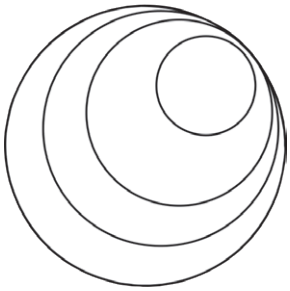	**Cube**
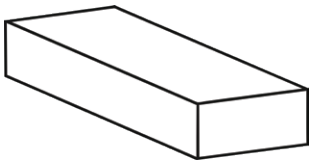	**Cone**
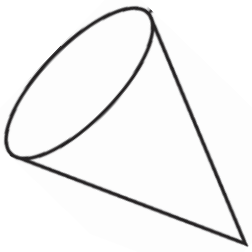	**Cylinder**

3D Object Properties **Answers**

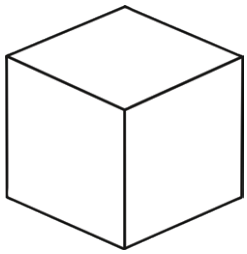	**Cube**
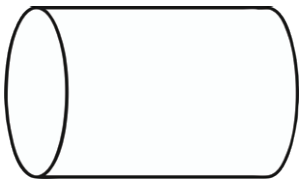	**Cylinder**
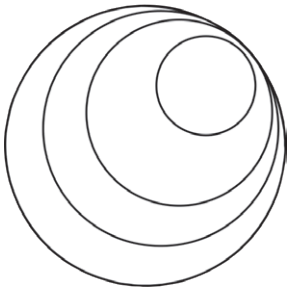	**Sphere**
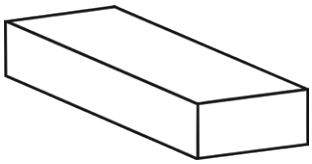	**Rectangular Prism**
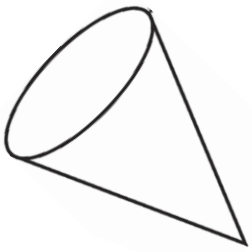	**Cone**